Date: _____

8.5 Solving Acute Triangle Problems

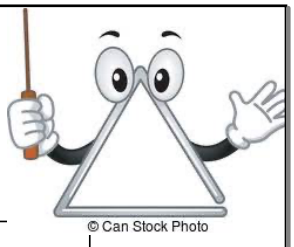

Given Information	Trying to Find	Use
A right triangle 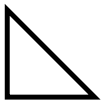	side/angle	
Two sides and an opposite angle. 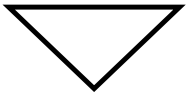		Sine Law
Two sides and a contained angle. 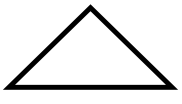		
Two angles and any side. 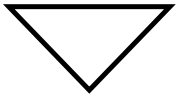		
Three sides. 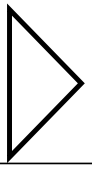		

Practice Problems

1. A helicopter is 700 m directly above a highway. The angle of depression to exit 85 is 75°. The next exit is located 2 km from exit 85. Determine the angle of depression from the helicopter to the next exit.

2.

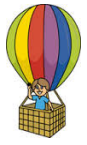

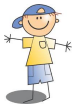

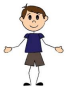

Jax and Colby are standing 600 m apart in a field. Emad is in a hot air balloon somewhere in between Jax and Colby. The angle of elevation to the balloon from Colby is 55° and the angle of elevation from Jax to the balloon is 68°. Determine the height of the balloon.